www.thegomom.com

Contributed by: Lilian Adre Ramos Yeo

Please use A4.

Directions: Draw a set that is MORE than the given set.

1.

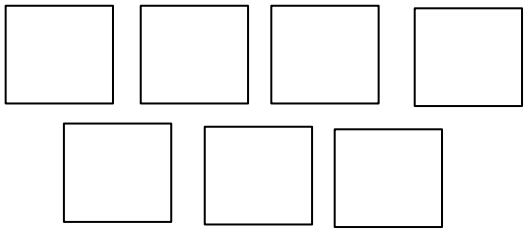

2.

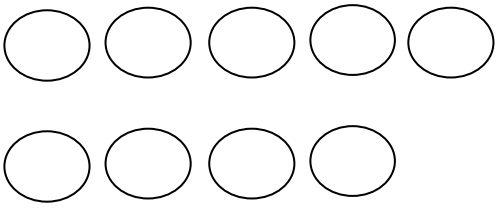

Directions: Draw a set that is LESS than the given set.

1.

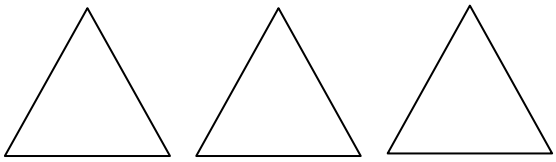

2.

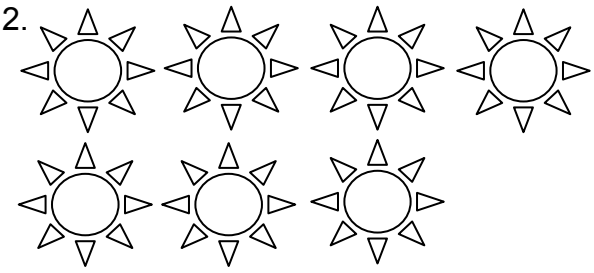

3.

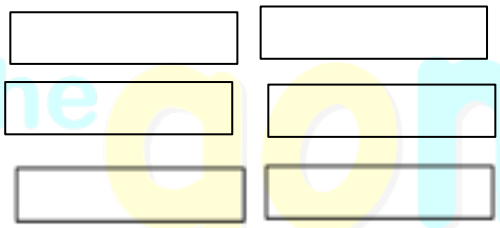

Worksheet made by www.thegomom.com. All rights reserved.

Answer Key:
1. Draw 8 or more squares
2. Draw 9 or more circles.
3. Draw 6 or less suns.
4. Draw 5 or less rectangles.

Worksheet made by www.thegomom.com. All rights reserved.